1.

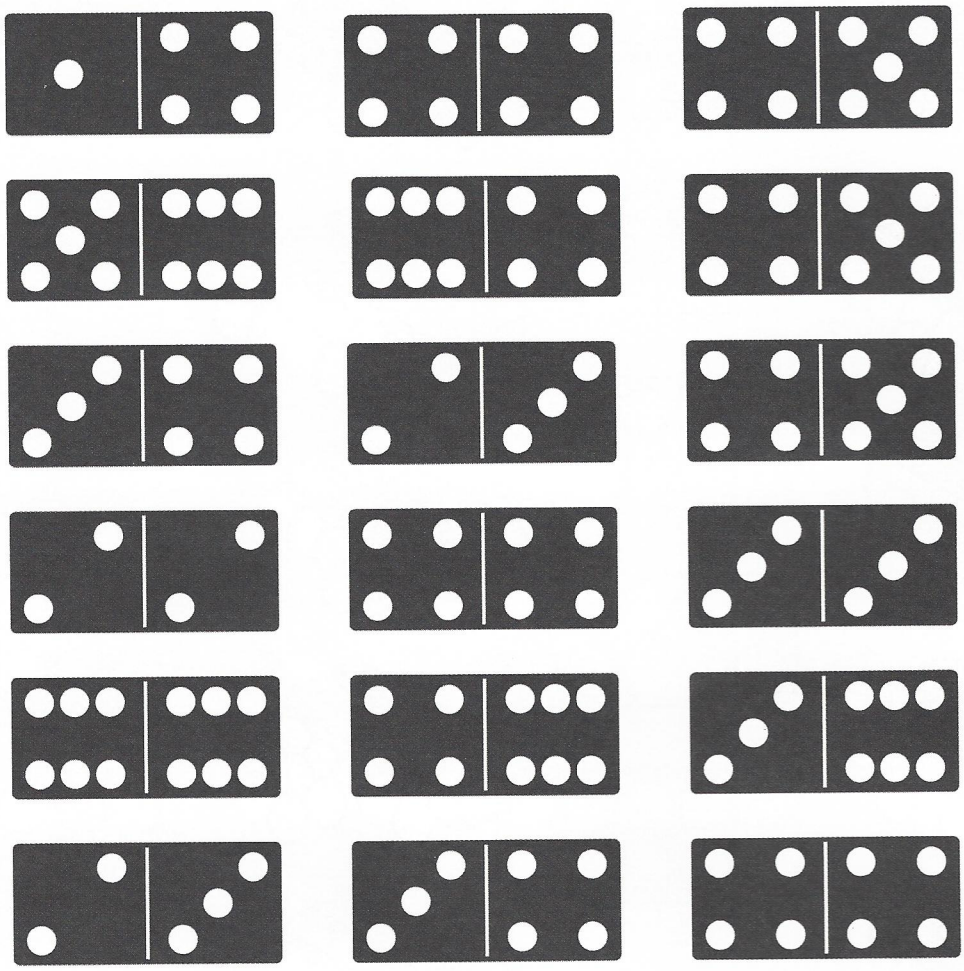

Welke dominosteen hoort bij het getal?

Omcirkel.

8

11

9

6

12

7

2. Hoeveel stippen op de dominosteen?

Teken.

11

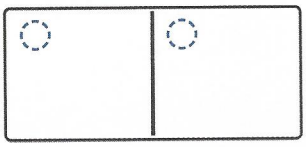

12

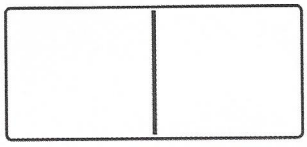

8

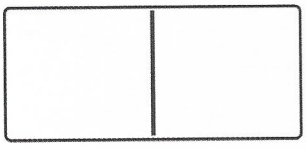

9

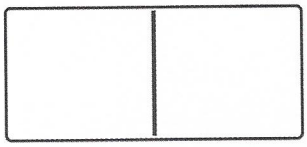

4

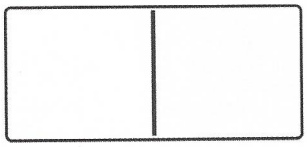

10

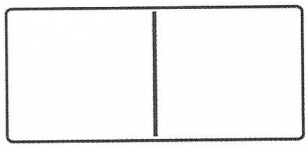

3.

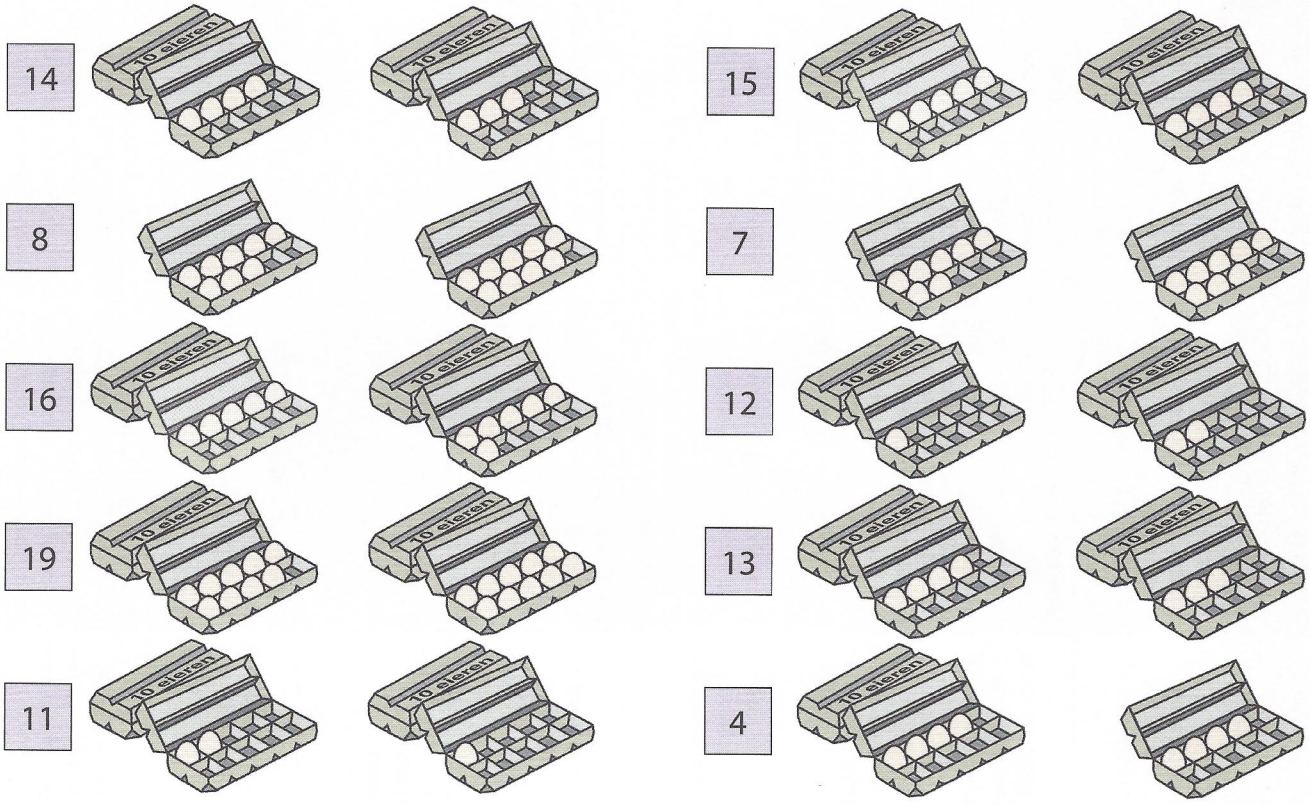

Welke eierdoos hoort bij het getal?

Omcirkel.

4.

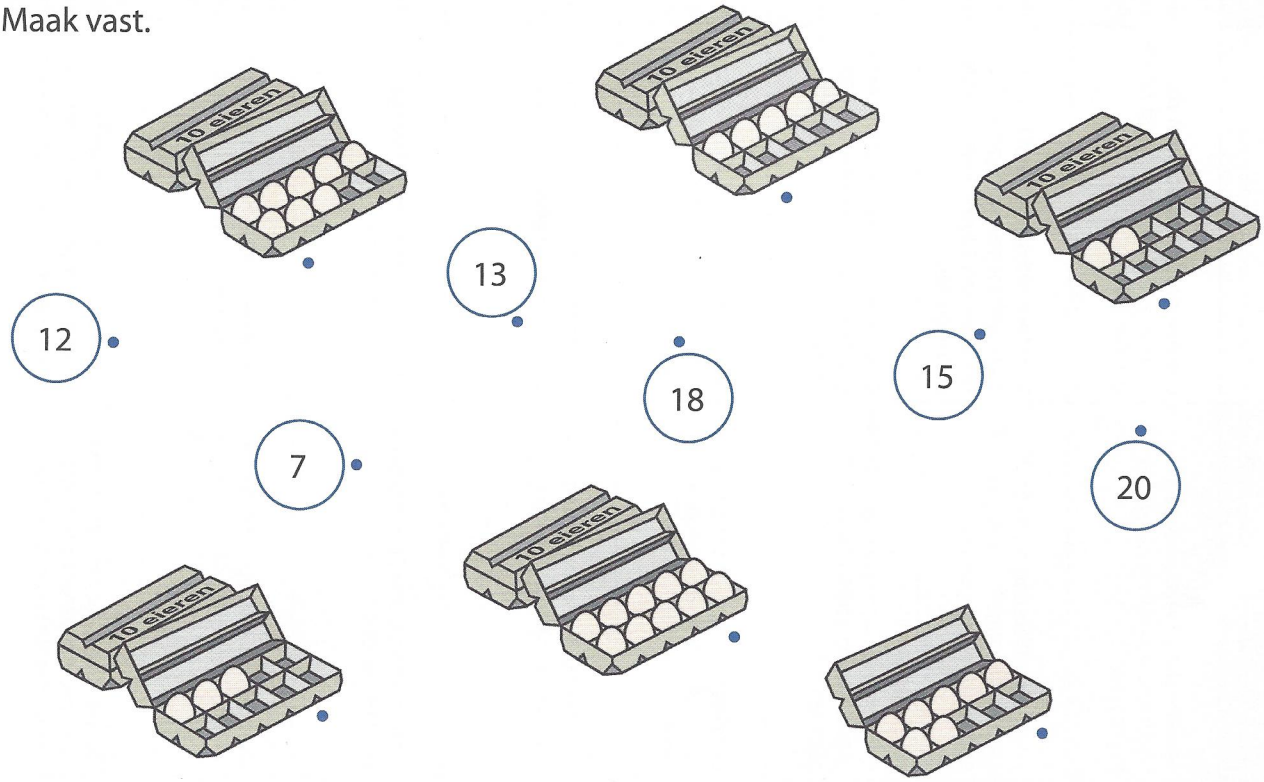

Welk getal hoort bij de eierdoos?

Maak vast.