1. Hoeveel apen tel je?

Omcirkel.

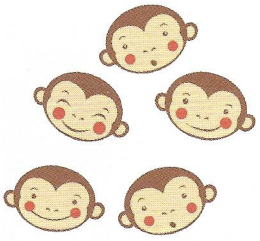

3 4 5

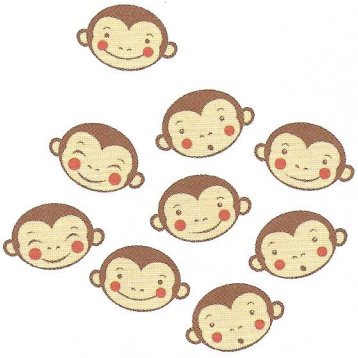

8 9 10

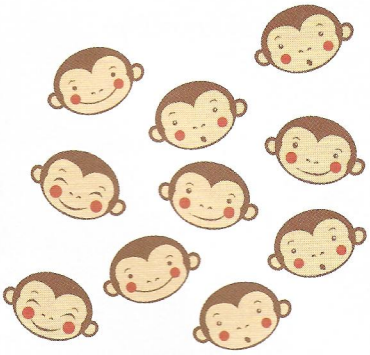

10 11 9

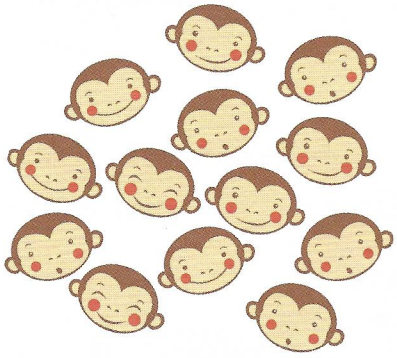

12 13 14

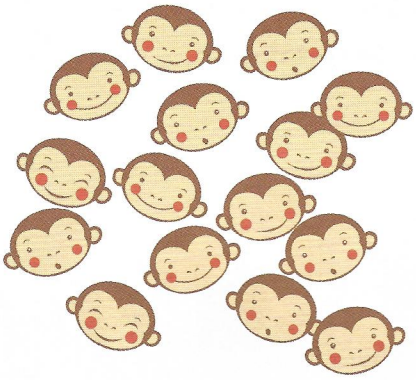

12 5 15

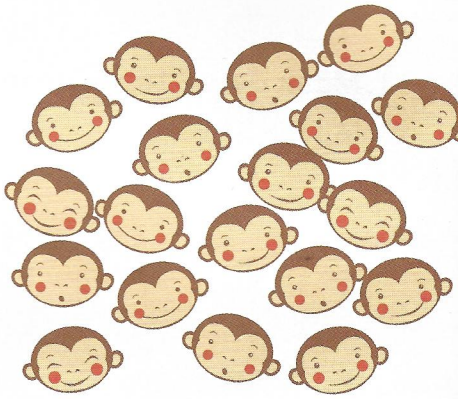

19 9 20

2. Hoeveel bananen tel je?

Vul in.

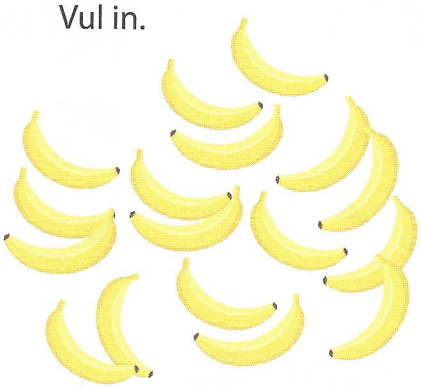

_____

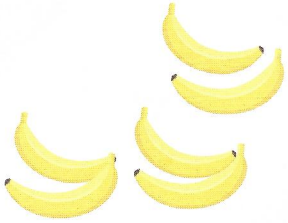

_____

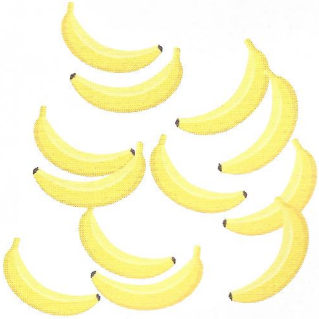

_____

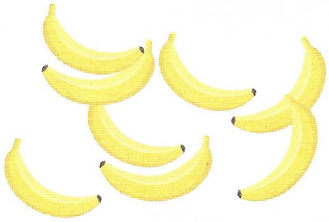

_____

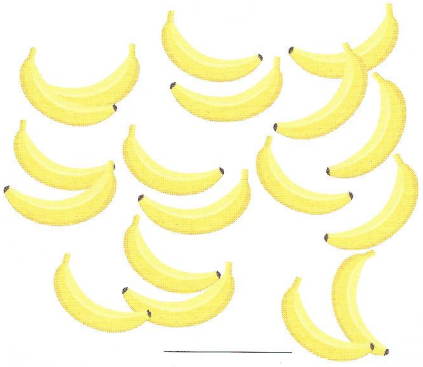

_____

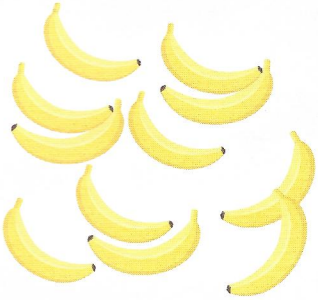

_____

3.

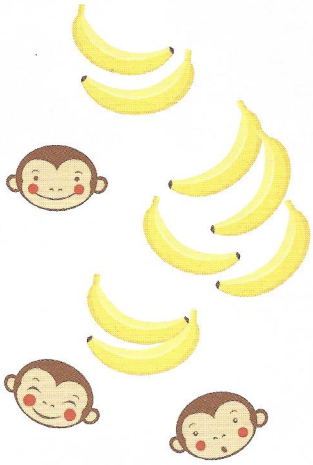

Hoeveel apen en hoeveel bananen tel je?

Vul in.

_____ apen

_____ bananen

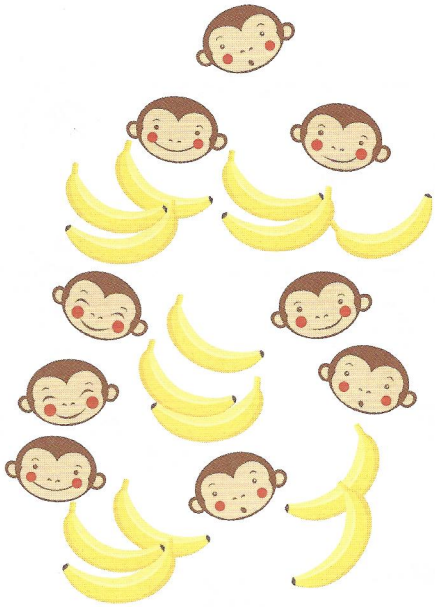

_____ apen

_____ bananen

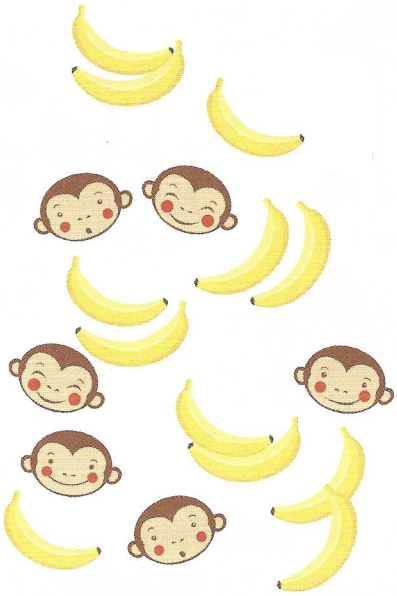

_____ apen

_____ bananen

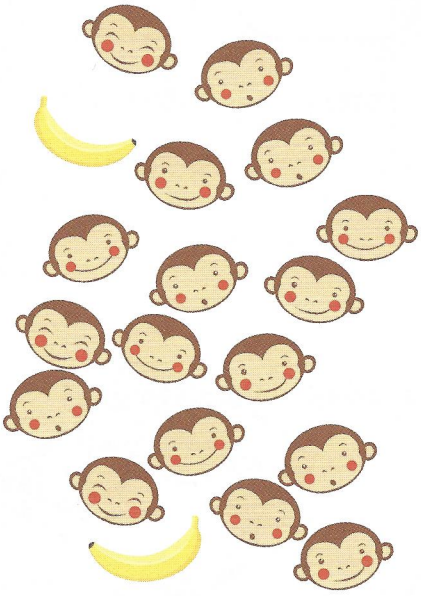

_____ apen

_____ bananen

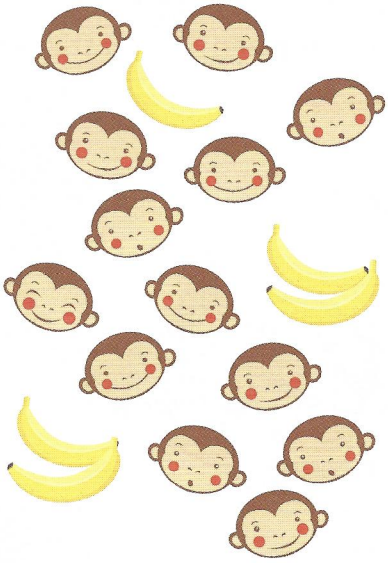

_____ apen

_____ bananen

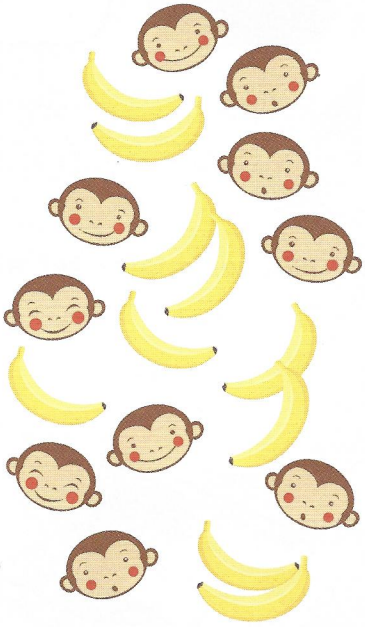

_____ apen

_____ bananen